These are activities that relate to the last two weeks of learning – Place Value within 20

Pick some activities you'd like to have a go at for today's session, you might want to pick things that you found tricky and need a little bit more practice with – you don't need to print all of the activities out that you chose to do, you can always just write the answers straight into your book!

Remember you could gather 20 small objects at home to help you with the activities and you can also use the 'Number Resources 1 - 20' document on the blended learning page.

Count the animals and write the amount in the circles.

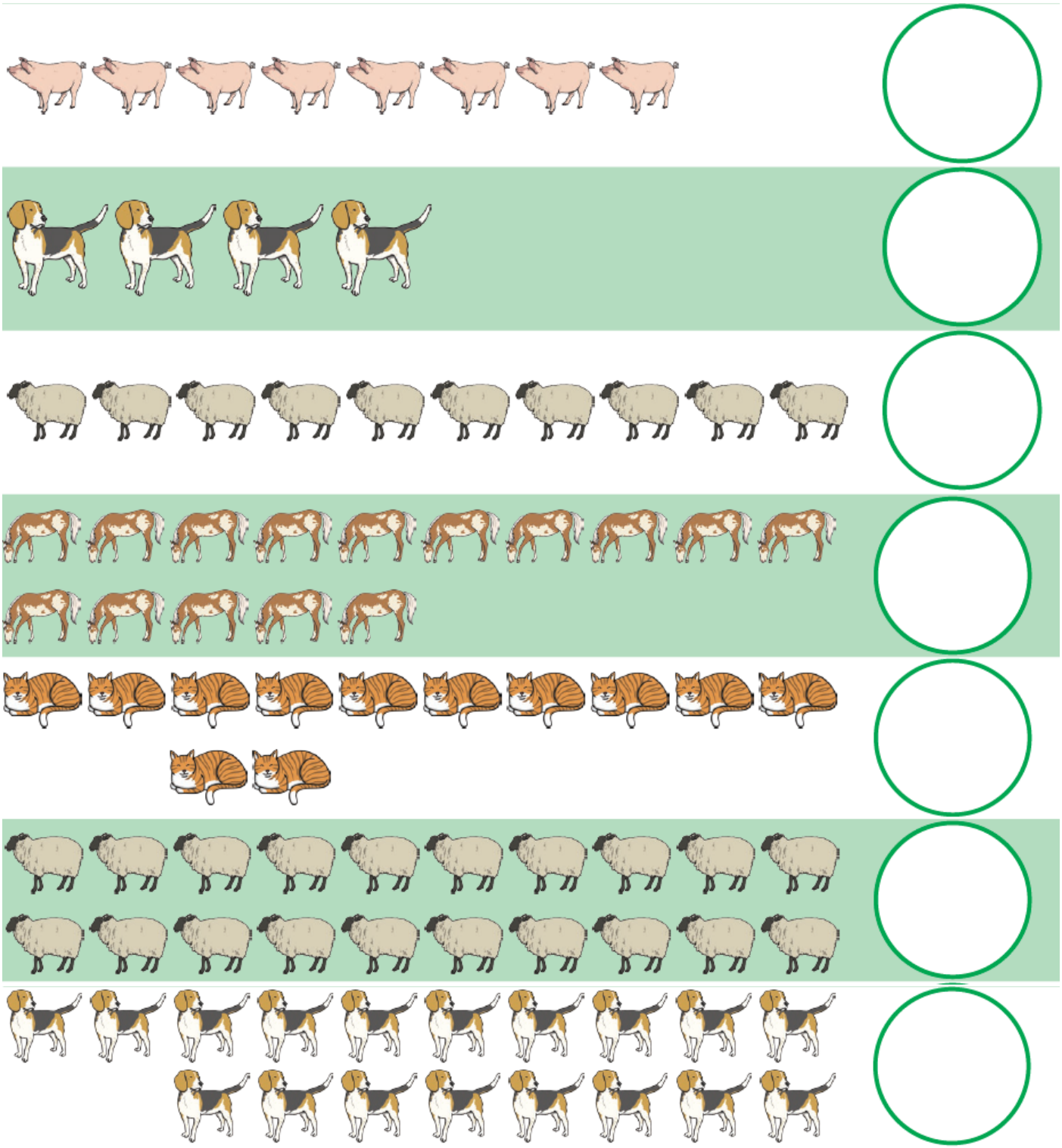

Cut out the cards and order the numbers from the smallest to the biggest.

0	19	11	9	20
17	3	12	4	8
6	2	5	1	10
15	13	18	14	7
16				

What is 3 more than your number?	Count on 10 from your number.	Which number comes after your number?
Count back 10 from your number.	Which number comes before your number?	Count on in 2s from your number.
Count from your number up to 100 (or 20 or 50).	Count back from your number to zero.	Is your number even or odd?

Pick anumber between 11 and 2- pick a card and answer the question on your card about your number.

Cut out the boxes and count the objects inside of them – Can you put them in the correct order?

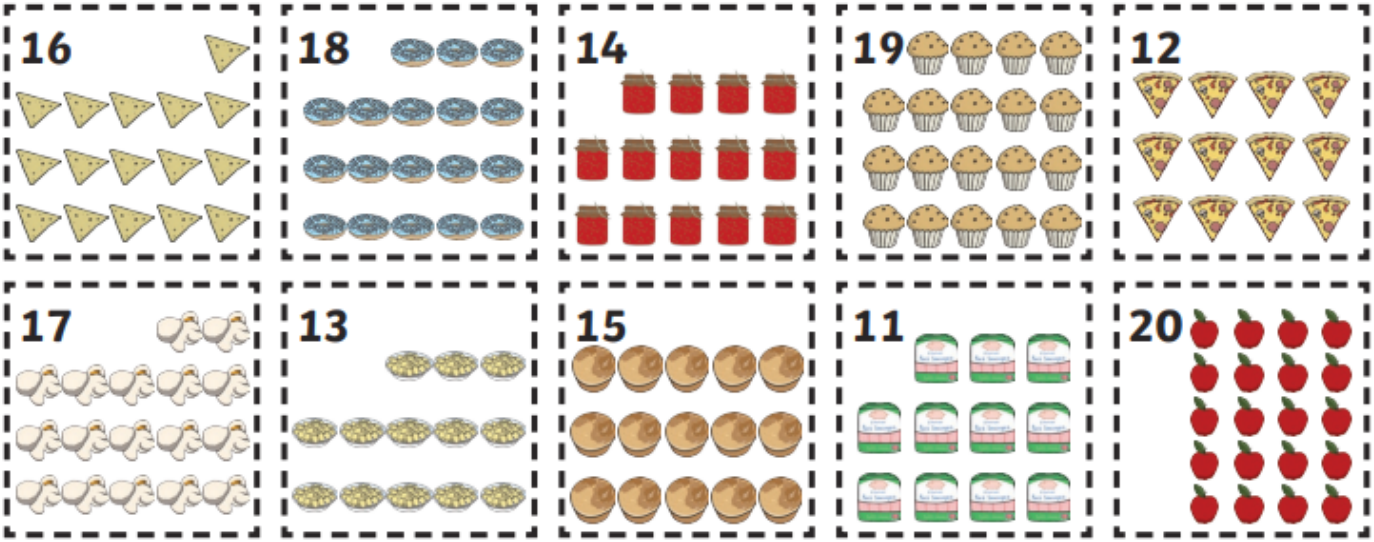

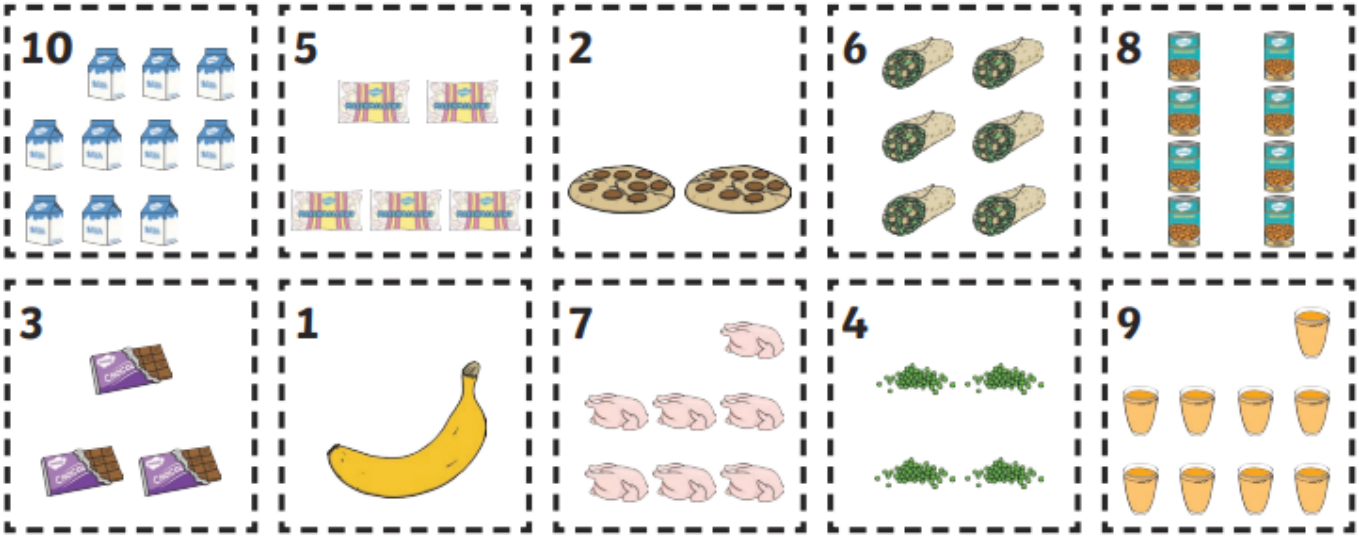

One more, one less.

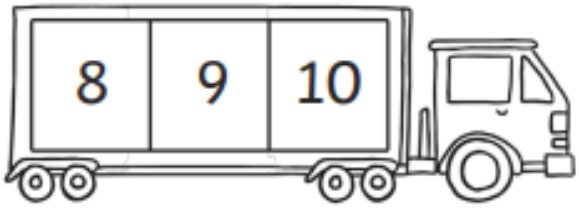

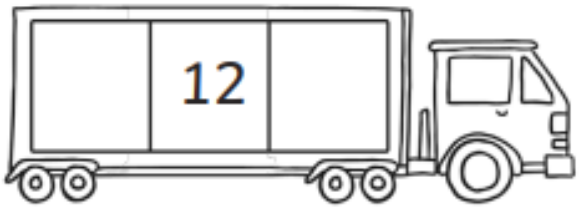

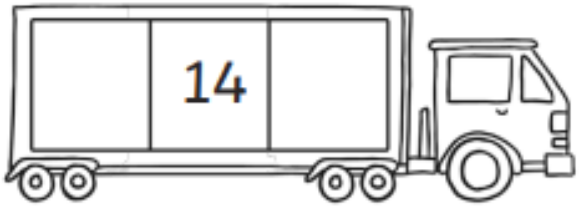

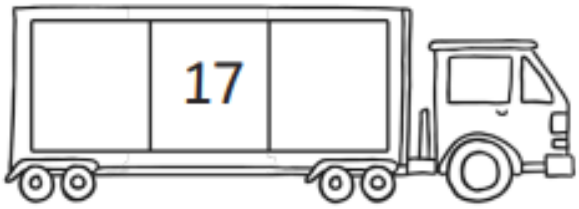

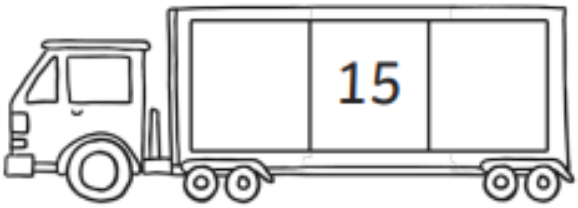

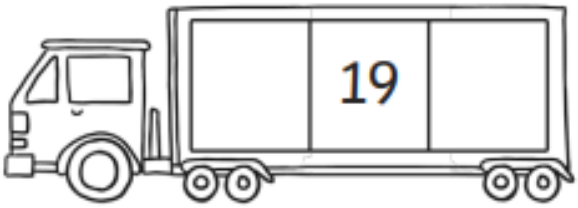

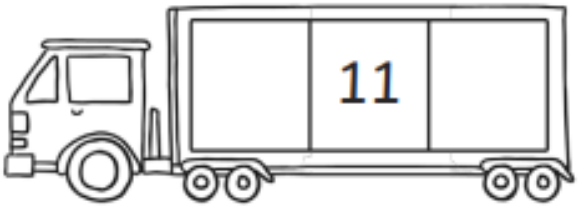

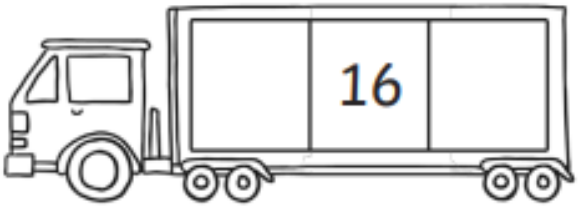

Can you write the correct numbers in the empty stars?

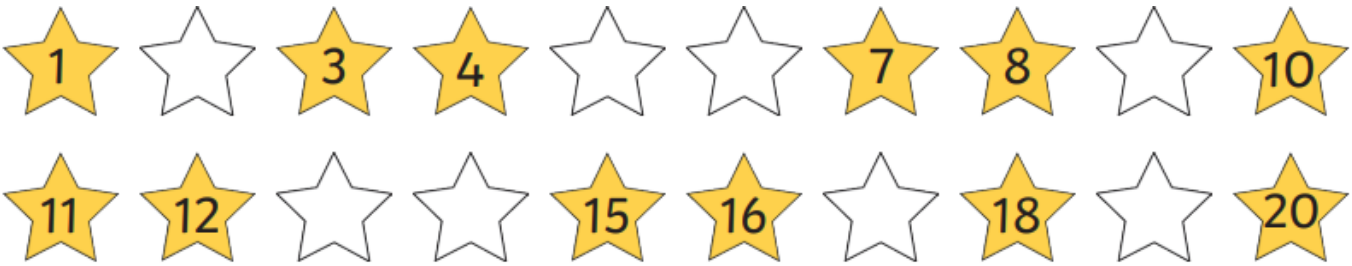

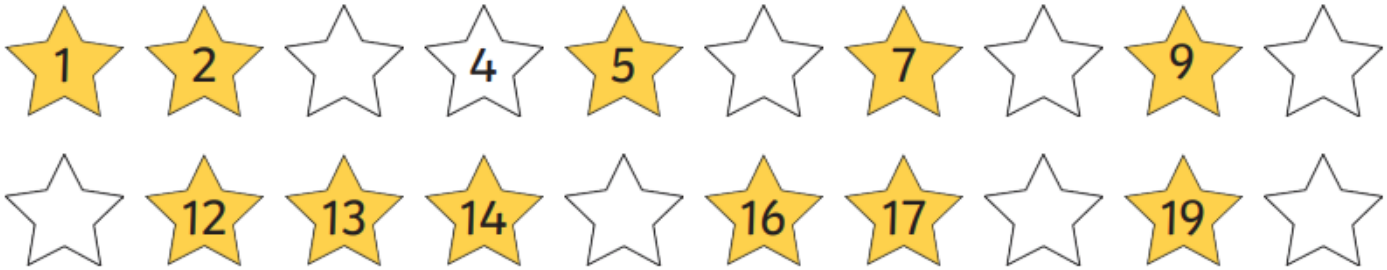

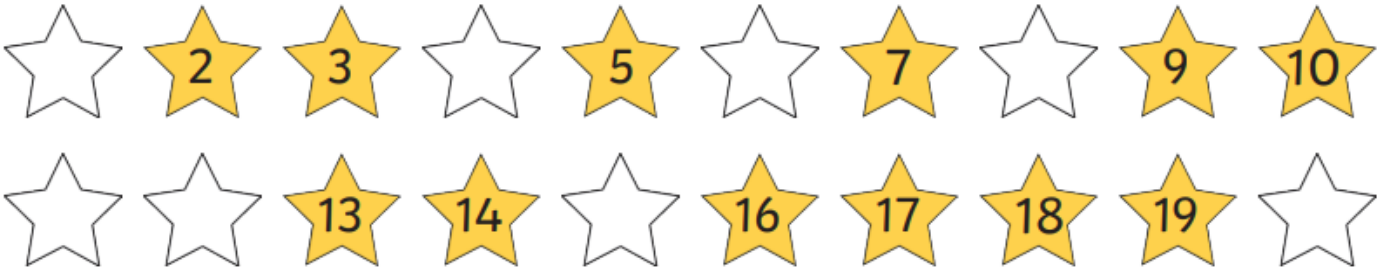

Fill in the gaps to complete the sequence snakes.

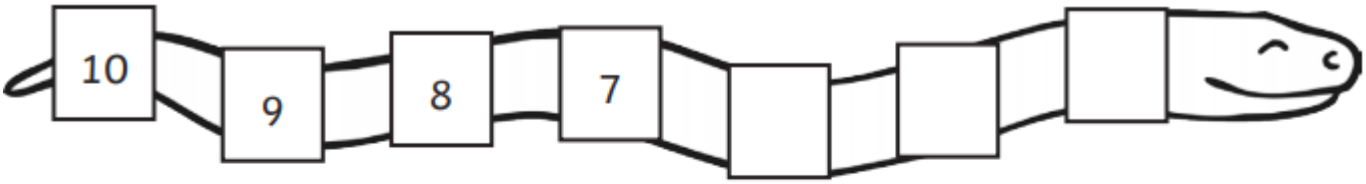

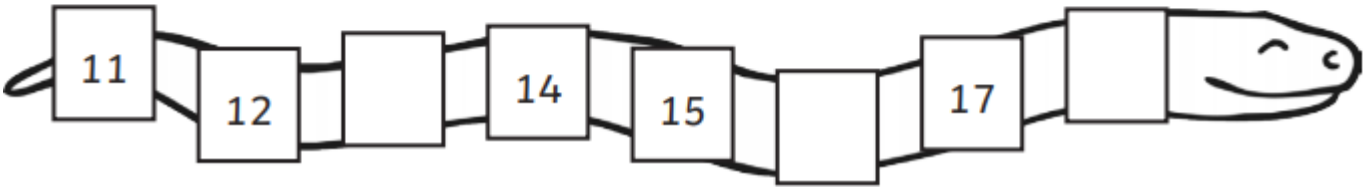

Tens and Ones.

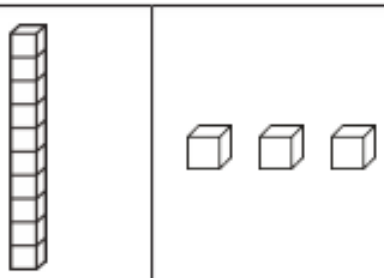

tens	ones

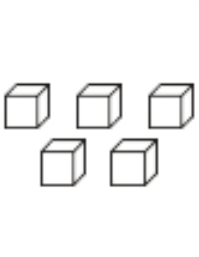

tens	ones

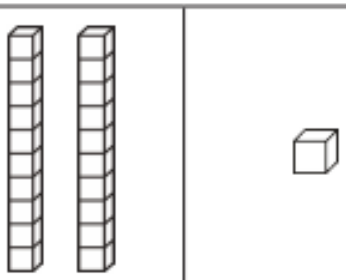

tens	ones

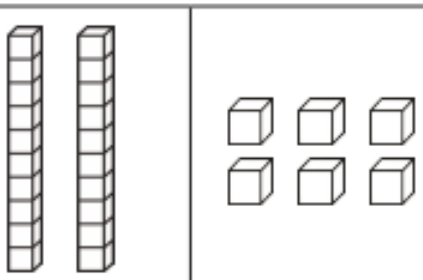

tens	ones

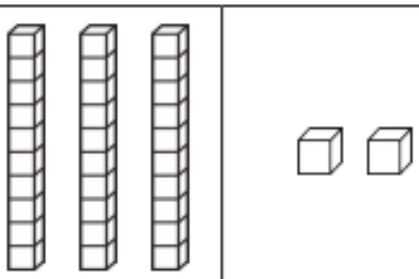

tens	ones

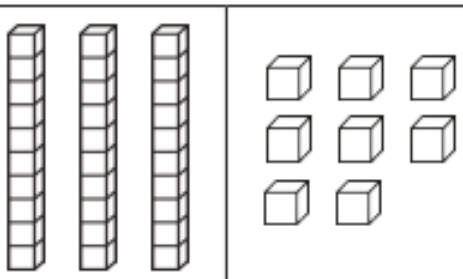

tens	ones

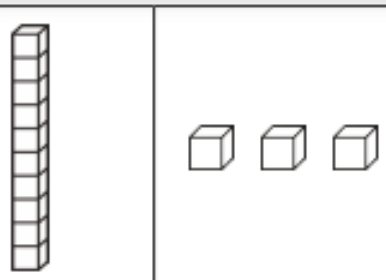

tens	ones

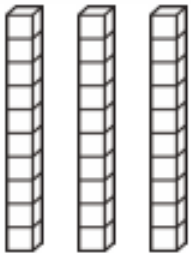

tens	ones

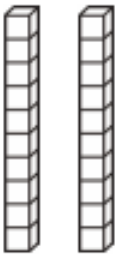

tens	ones

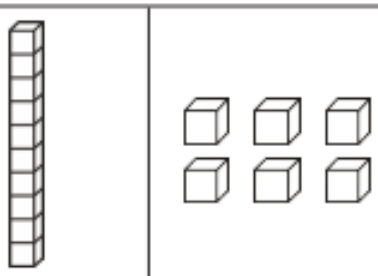

tens	ones

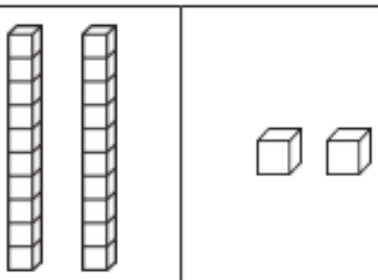

tens	ones

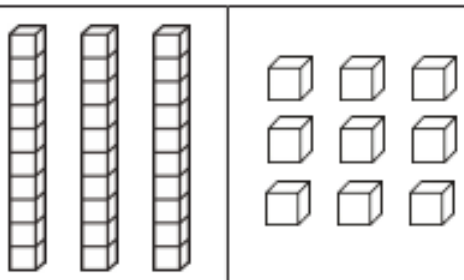

tens	ones

Reading and Writing Numbers to 20.

Can you fill out any missing boxes for each of the numbers below? The first one has been done for you to show you what to do.

Numerals	Number in Words	Tens	Ones	Illustration
20	twenty	2	0	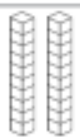
17	seventeen			
9				
	two	0	2	
		1	5	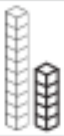
4				
	eleven			
				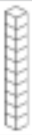
		0	7	

Greater than or less than.

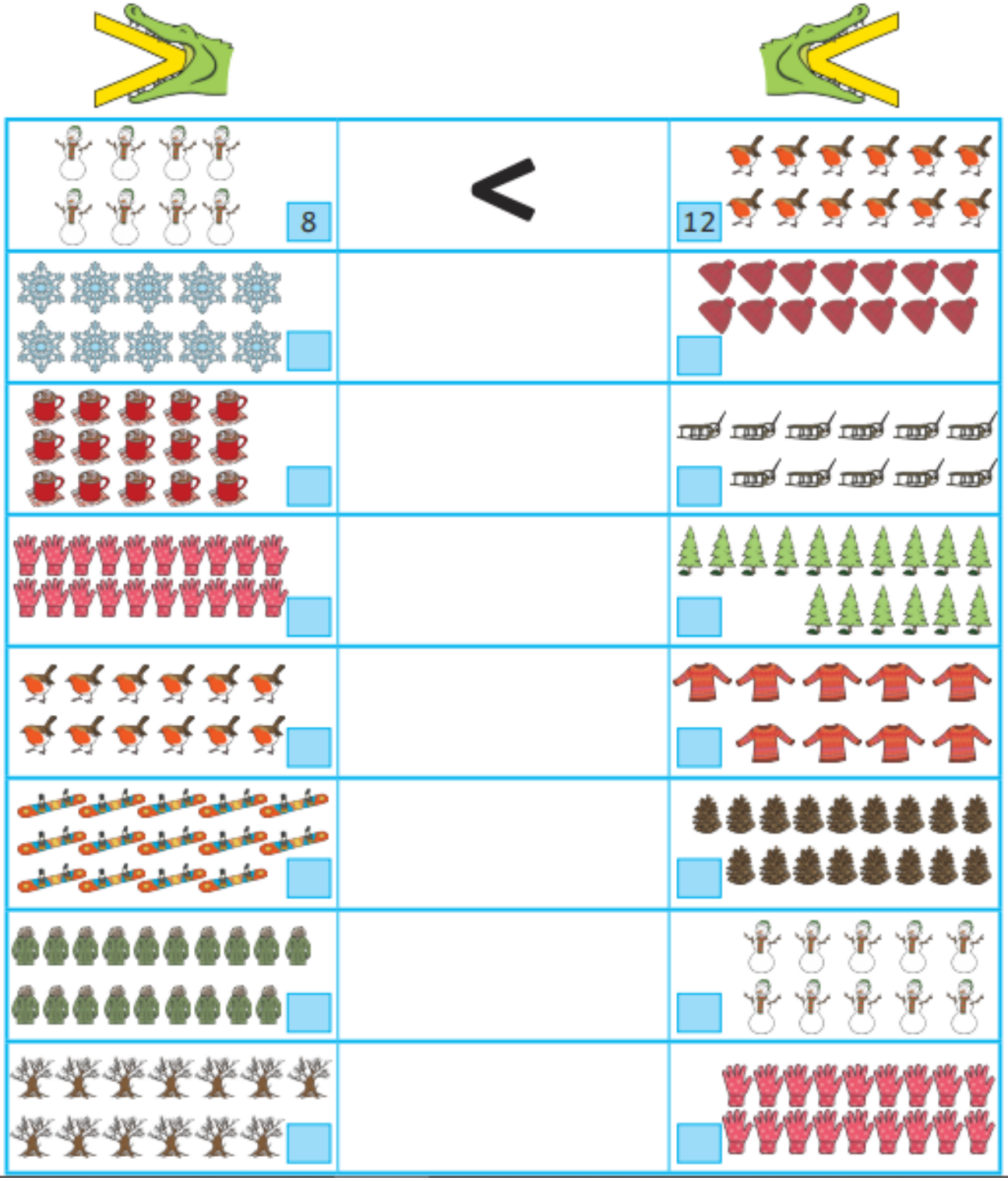

Count the winter-themed objects in each box. Then, draw the correct symbol in the middle box to show which is greater. Remember – the crocodile always wants to eat the bigger number. The first one has been done for you.

Problem solving and reasoning questions

Put the numbers 6, 19, 16 and 9 in the correct order.

_____

How many numbers come between 10 and 15?

_____

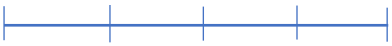

Which numbers are in the wrong place on this line?

13 17 15 14 16

_____

Match each number to its word by drawing a line.

2	five
5	three
7	seven
3	nine
0	one
6	four
4	eight
1	six
9	two
8	ten
10	zero

15	sixteen
11	twenty
18	thirteen
20	seventeen
13	fifteen
14	nineteen
16	eleven
17	eighteen
12	fourteen
19	twelve